Date: _____

Score: _____

8 2-D Shapes (1)

Write the names of the following shapes.

① 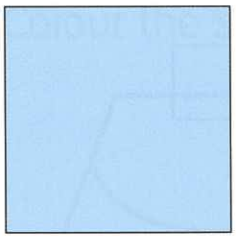 _____

② 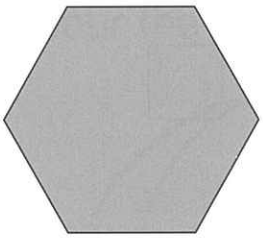 _____

③ 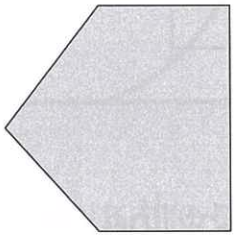 _____

④ 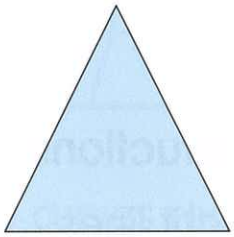 _____

⑤ 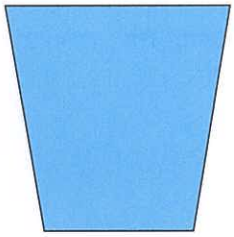 _____

⑥ 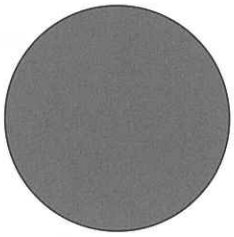 _____

Follow the instructions and colour the shapes below.

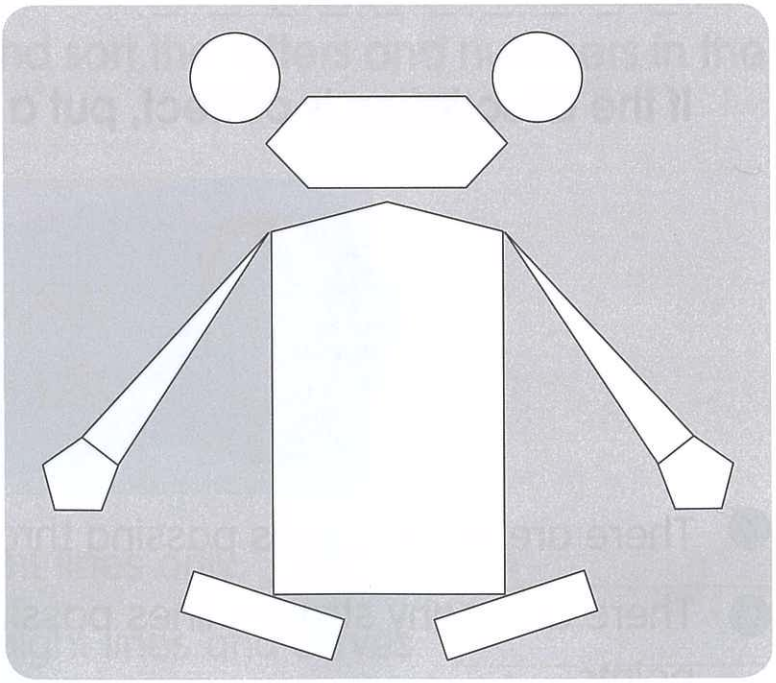

⑦ Colour triangle(s) red.

⑧ Colour quadrilateral(s) purple.

⑨ Colour pentagon(s) orange.

⑩ Colour hexagon(s) green.

⑪ Colour circle(s) brown.

Count the numbers of sides and write the names of the following shapes.

⑫

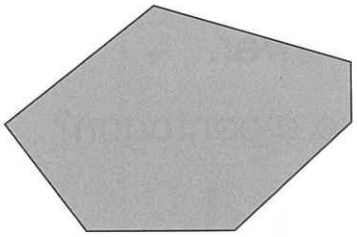

This shape has ____ sides.

It is a _____.

⑬

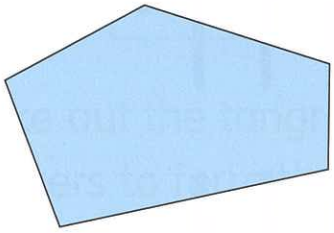

This shape has ____ sides.

It is a _____.

⑭

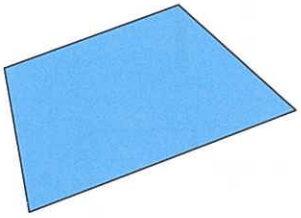

This shape has ____ sides.

It is a _____.

Write the names of the 2-D shapes on the left. Then circle the same type of shapes on the right.

⑮

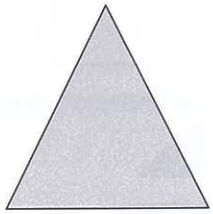

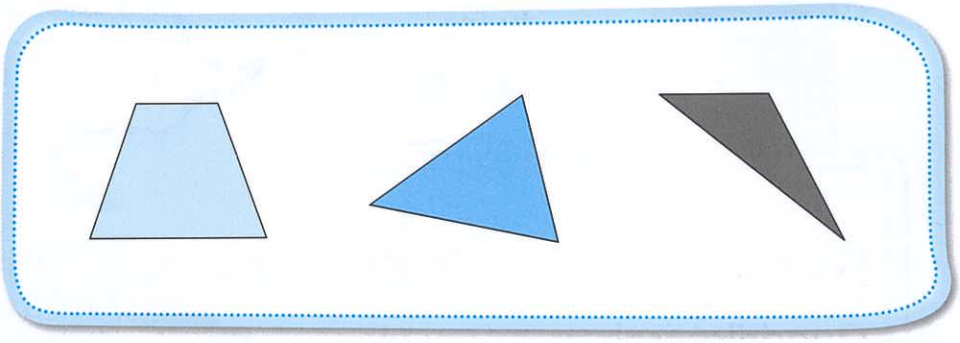

_____

⑯

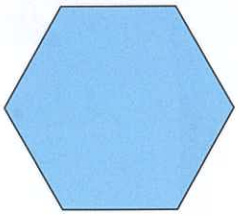

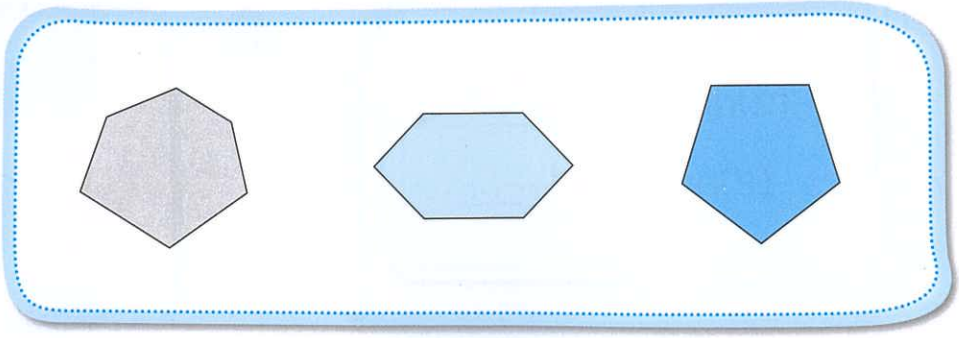

_____