Date: _____

Score: _____

14 Centimetre and Centimetre Ruler

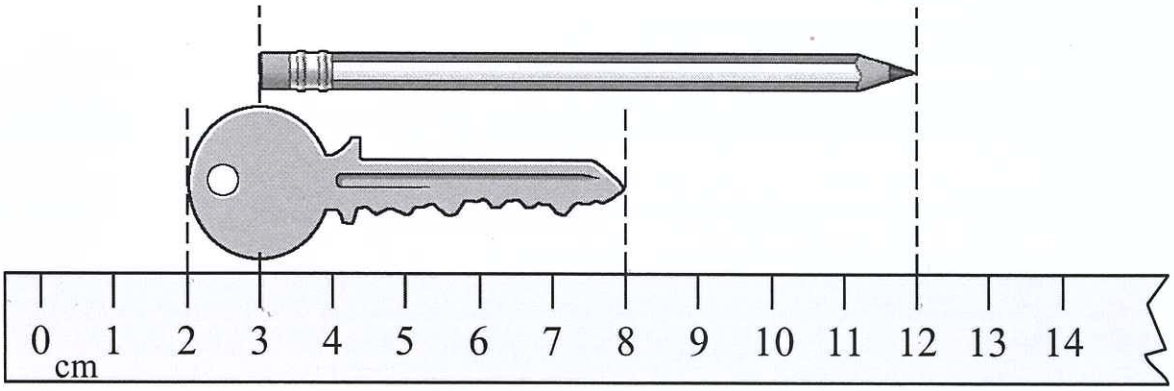

Look at the picture and answer the questions.

1. 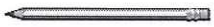 is ____ cm long.

2. 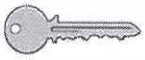 is ____ cm long.

3. 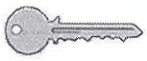 is ____ cm (longer / shorter) than 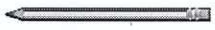 .

(Circle the answer)

Measure and compare the length of the ribbons.

4. 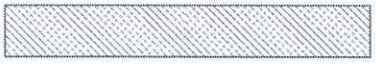 is about ____ cm long.

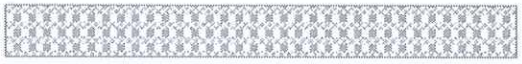 is about ____ cm long.

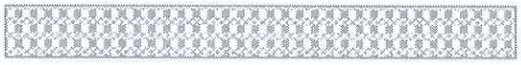 is about

____ cm (longer / shorter) than 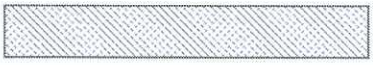 .

(Circle the answer)