13 Division (1)

Sort the objects with the stickers provided. Then write the correct number in each ☐.
(Questions 1 – 4)

1.

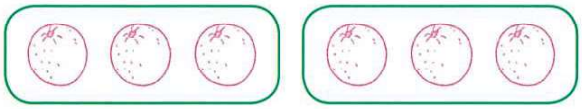

Put 6 oranges into 2 groups equally.

There are 3 in each group.

2.

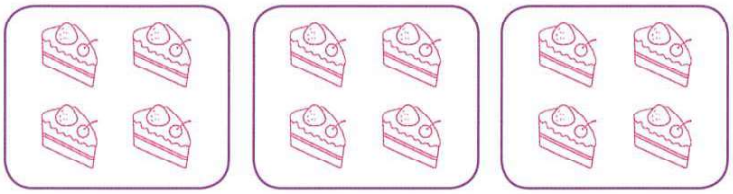

Put 12 cakes into 3 groups equally.

There are 4 in each group.

3.

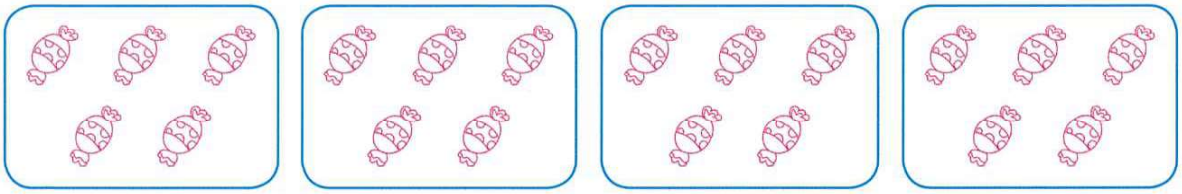

4 children share 20 candies equally.

Each child gets 5 .

4.

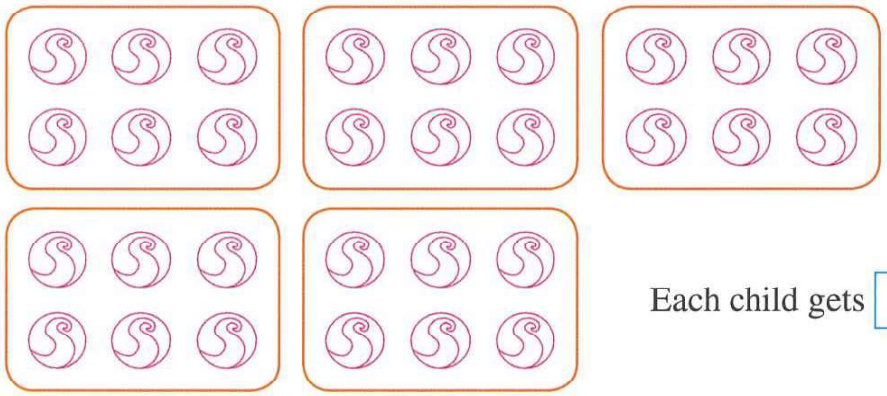

5 children share 30 marbles equally.

Each child gets 6 .