SSCPS (19-20) G3 logic problem

Name: _____ **Class: 3__( )**

Date: _____

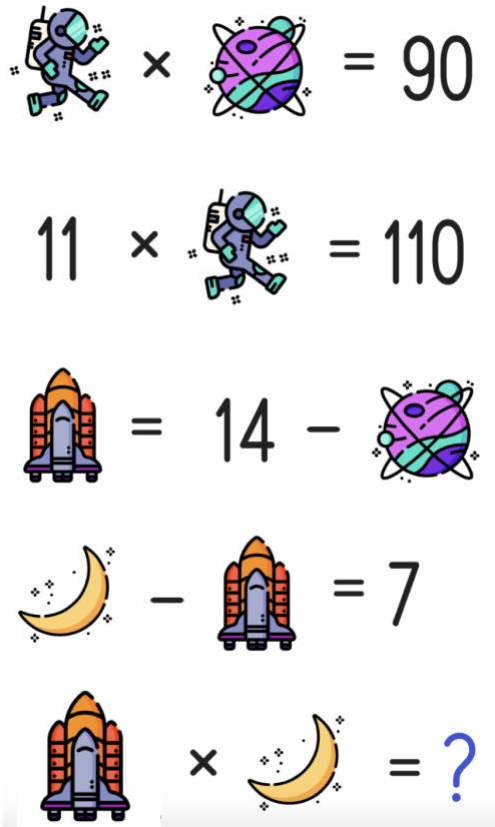

Find the value of “?” and show your steps in the box below.