Date: _____

Score: _____

7 Points, Straight Lines and Curves

Look at each figure below, put a '✓' in ☐ if it is formed by straight lines only, put a '○' if it is formed by curves only and put a '△' if it is formed by straight lines and curves.

1. 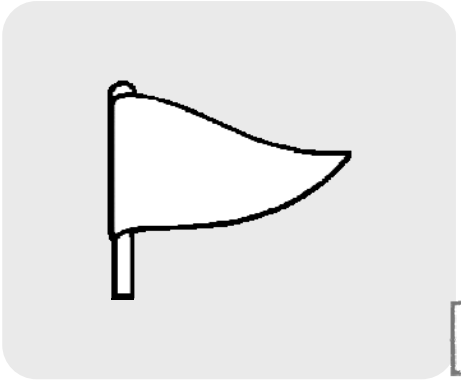

2. 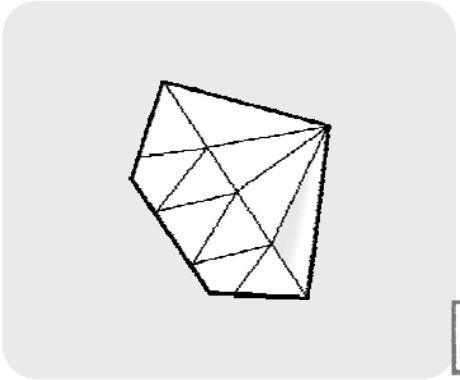

3. 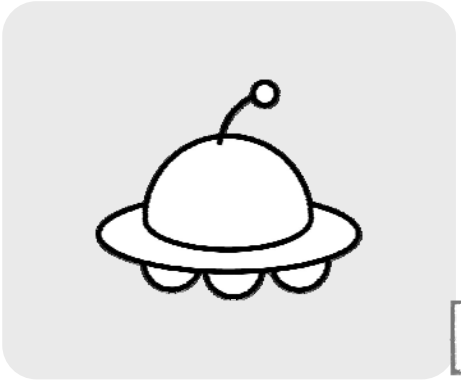

4. 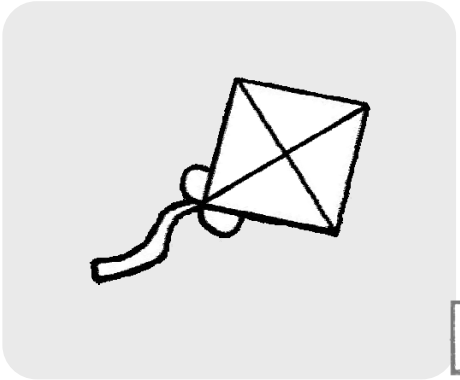

Colour the straight lines orange and the curves blue.

5. 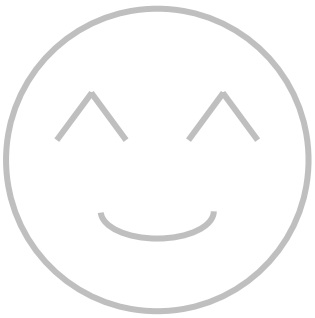

6. 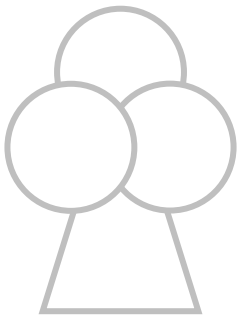

Sort the following letters and numbers into groups.

ID NO: 456

7. Formed by straight lines only: _____

8. Formed by curves only: _____

9. Formed by straight lines and curves: _____

Follow the instructions to add straight lines or curves to draw pictures.

10.

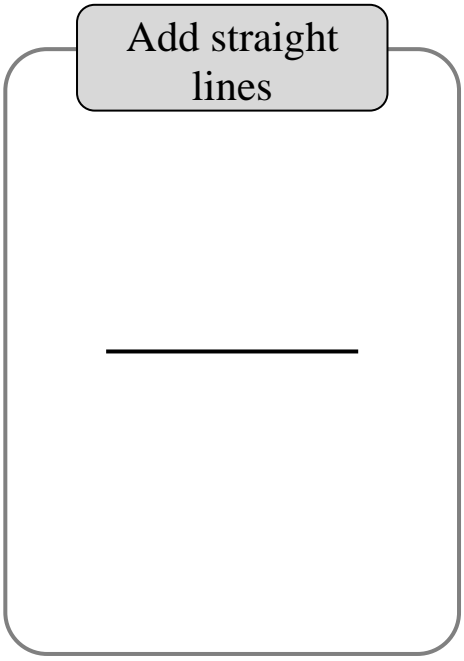

The picture looks like

_____.

11.

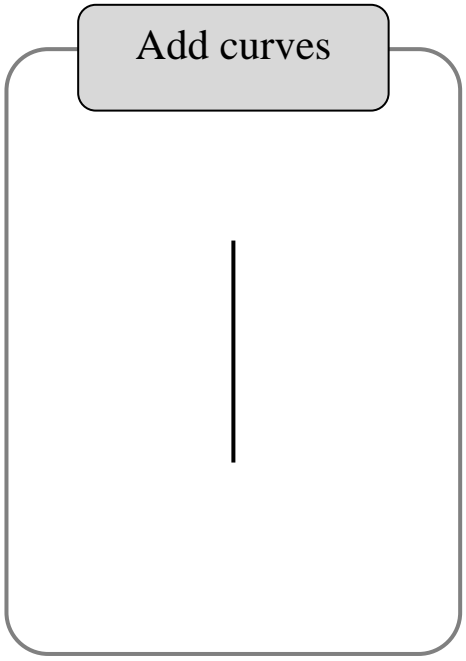

The picture looks like

_____